Maths Recording Time Worksheet - minutes in hours/hours in a day

Remembering to say your 'time rhyme'/counting in 5s/using your clocks, it will help you to answer the below questions:

1.

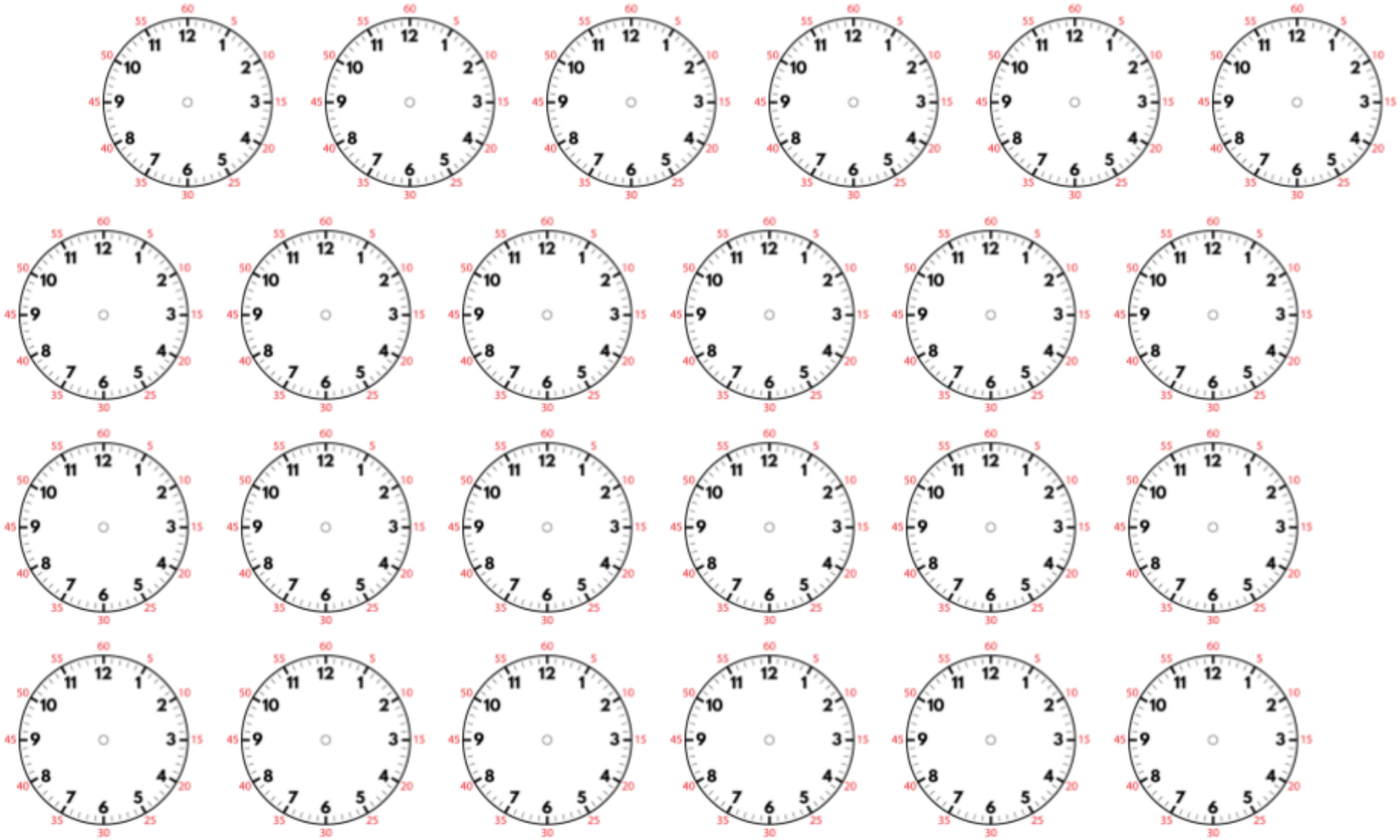

Starting from midnight show every hour on the clocks for a full day.

There are ☐ hours in a day.

Recording Time of minutes in hours/hours in a day

Remembering to say your 'time rhyme'/counting in 5s/using your clocks, it will help you to answer the below questions:

2.

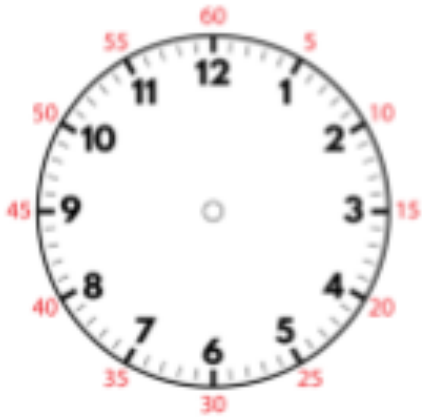

Using the clock, show how many minutes there are in 1 hour.

1 hour = _____ minutes

How many minutes would there be in 2 hours?

3.

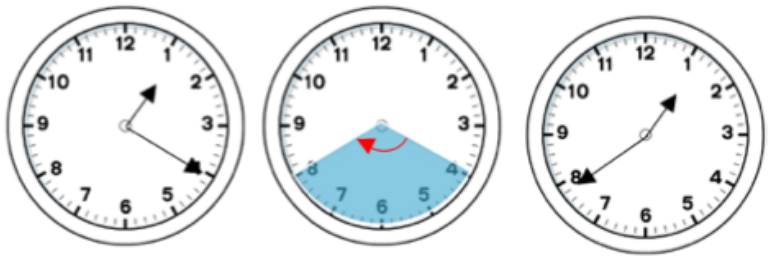

How much time has passed from the start to end time?

Start Duration End

Recording Time of minutes in hours/hours in a day

Remembering to say your 'time rhyme'/counting in 5s/using your clocks, it will help you to answer the below questions:

4.

Complete the table.

Start	End	Time passed	Duration
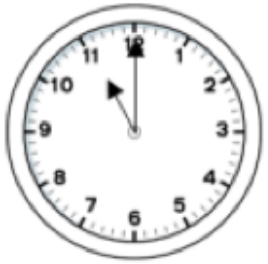	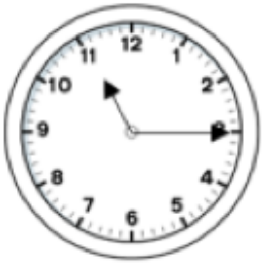	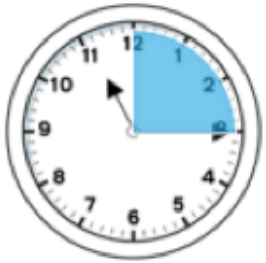	_____ minutes
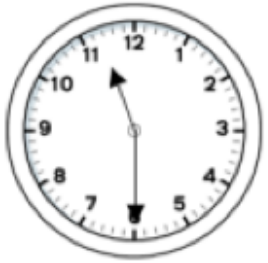	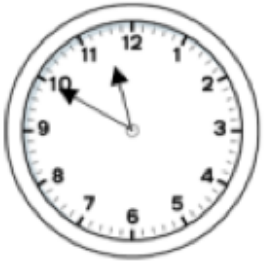	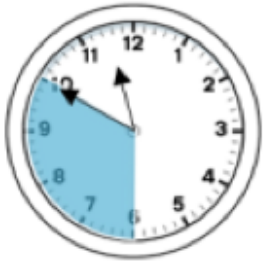	_____ minutes
5 past 2 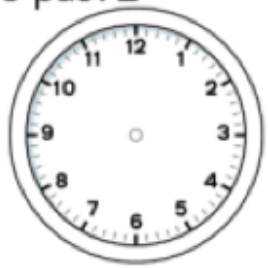	5 to 3 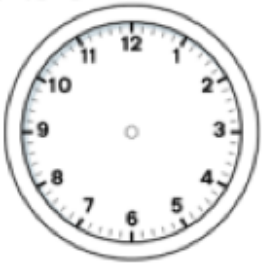	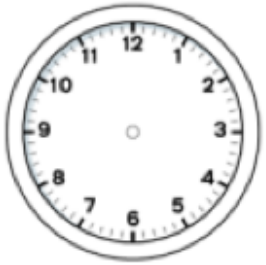	_____ minutes