How much money is in my piggy bank?

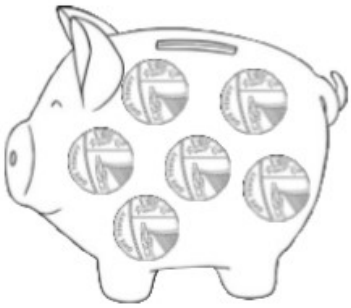

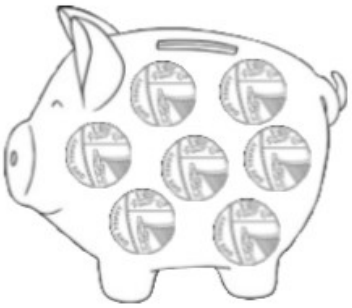

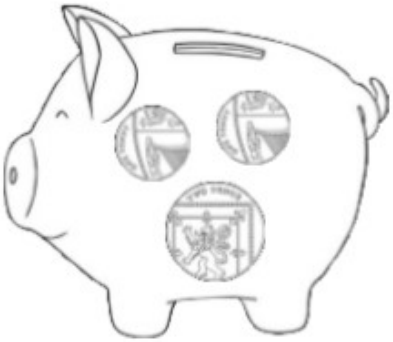

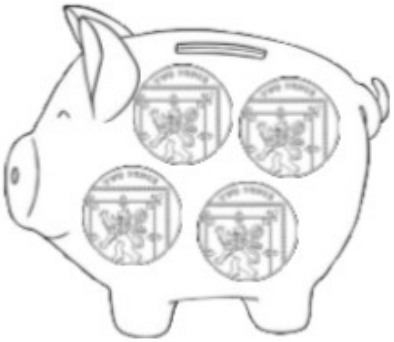

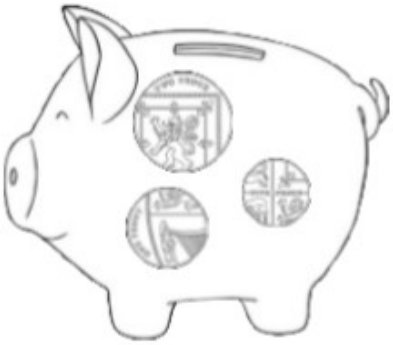

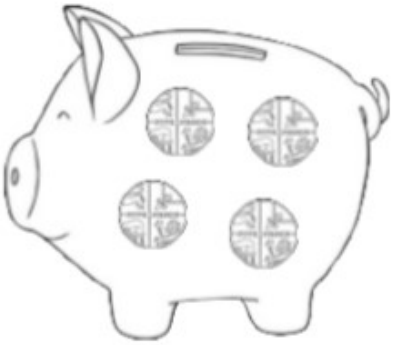

Make these amounts of coins by drawing the coins in the piggy banks or writing the coins value. Remember to use place value to help you. How many lots of ten? How many lots of one?

5p

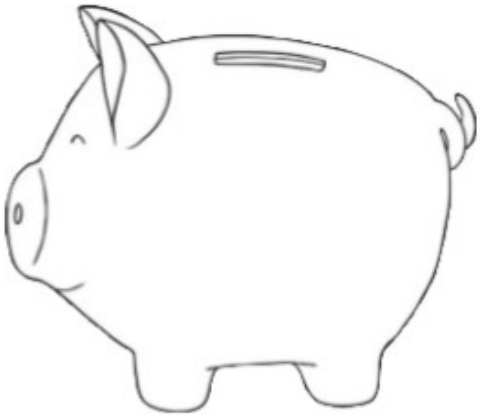

7p

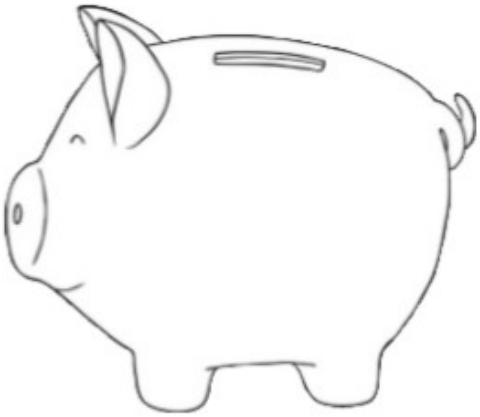

8p

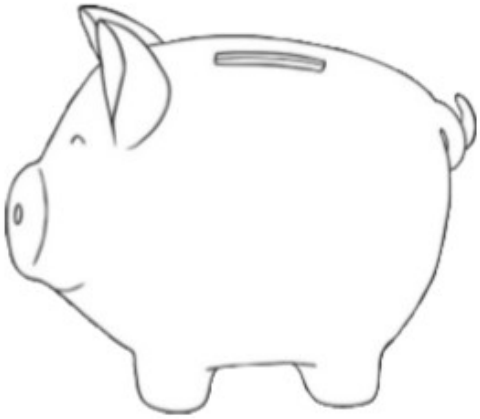

11p

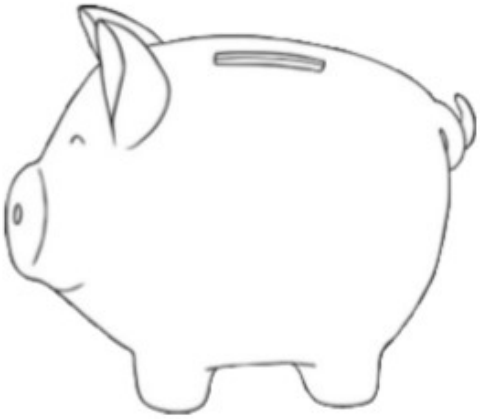

16p

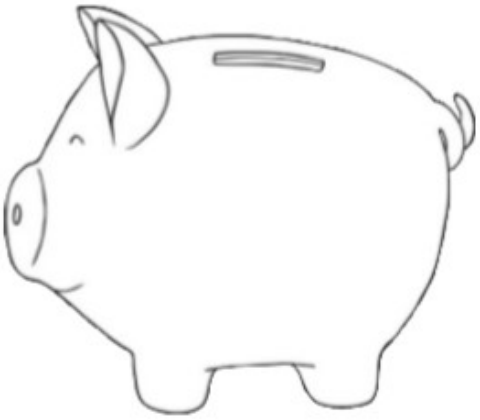

20p

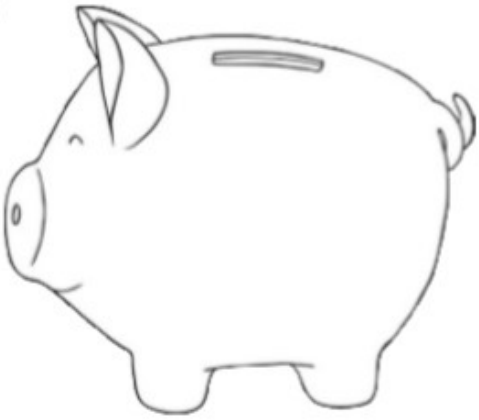