Maths Word Problems.

Find the sum in the problem. Try to write the sum out using the correct mathematical signs.

Example:

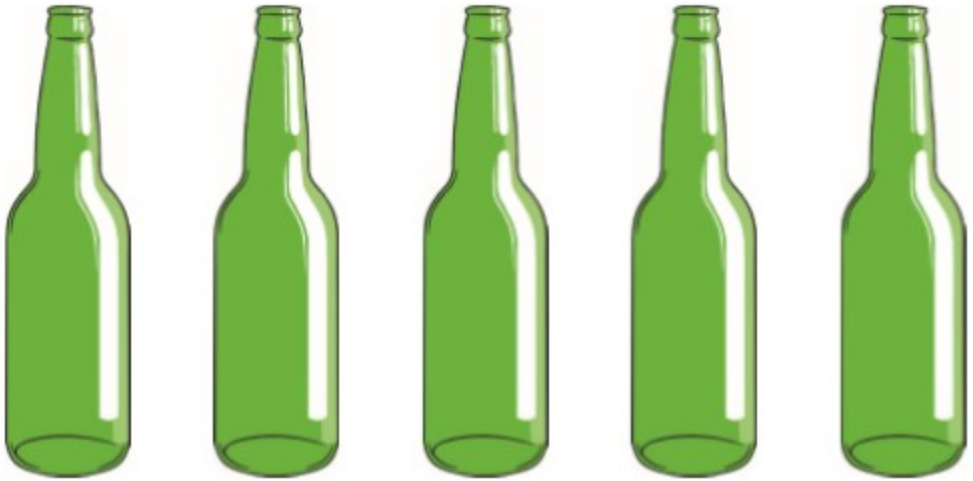

If you had 10 glass bottles and 3 of them smashed, how many of them would you have left?

10 - 3 = 7

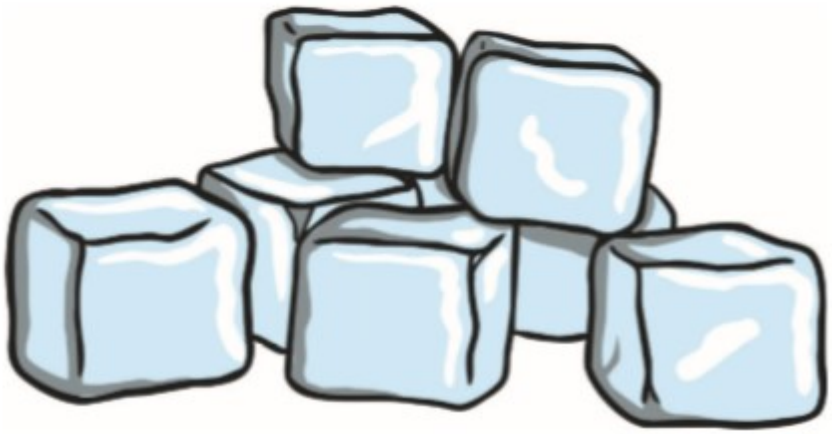

If you had 5 ice cubes and 2 of them melted, how many would you have left?

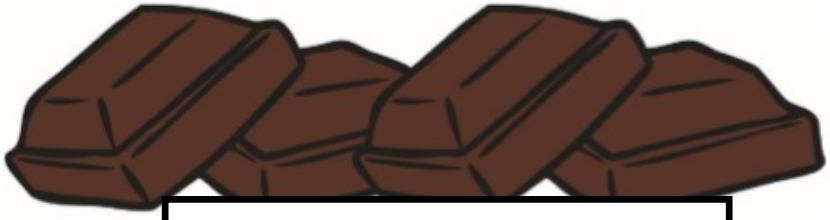

If you had 20 squares of chocolate and you ate 15 of them, how many would you have left?

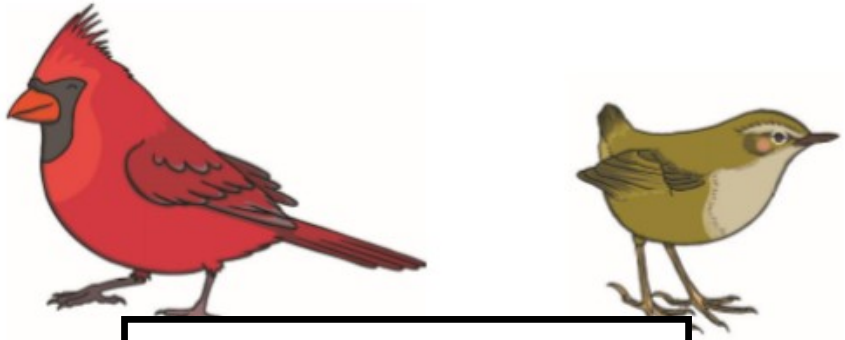

If you had 5 birds in your garden and 1 of them flew away, how many birds would you have left?

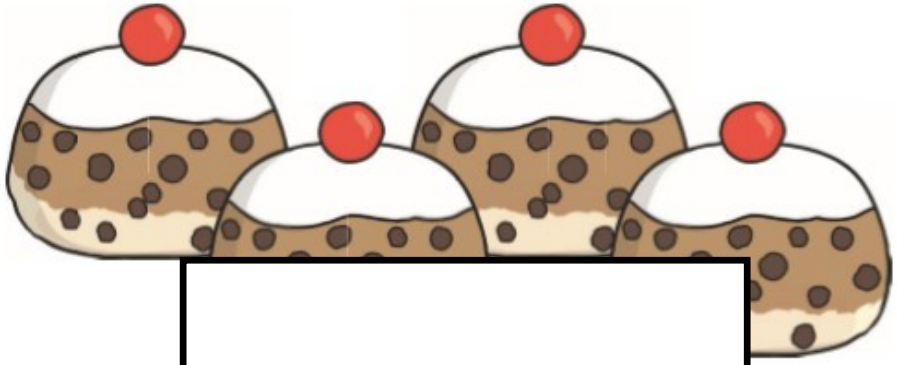

If you had 10 currant buns and 8 of them have been eaten, how many of them would you have left?

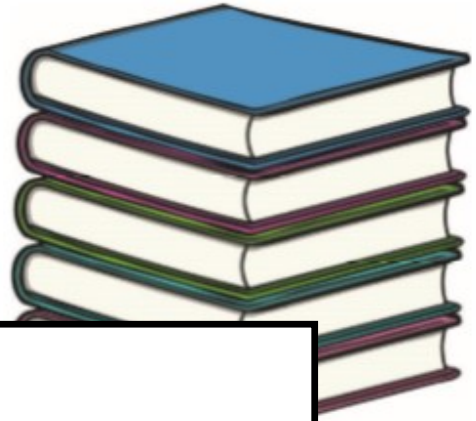

If you had 5 books and you have read 3 of them, how many would you have left?

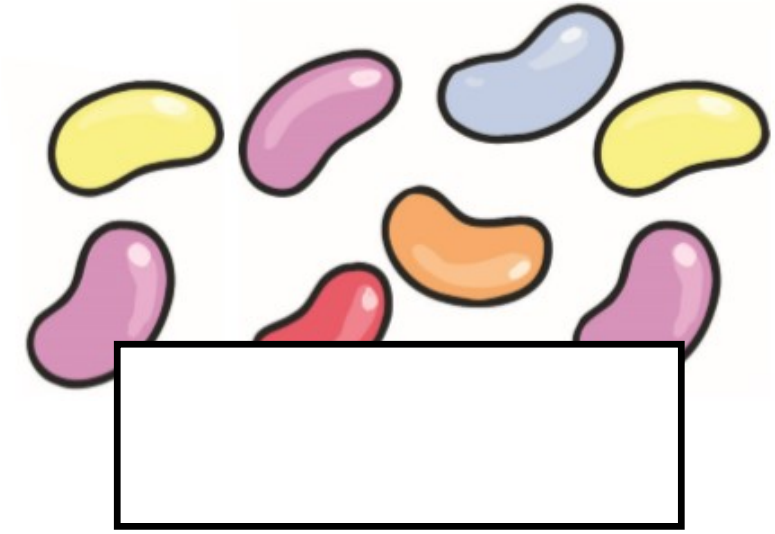

If you had 20 jelly beans and you have eaten 6 of them, how many would you have left?

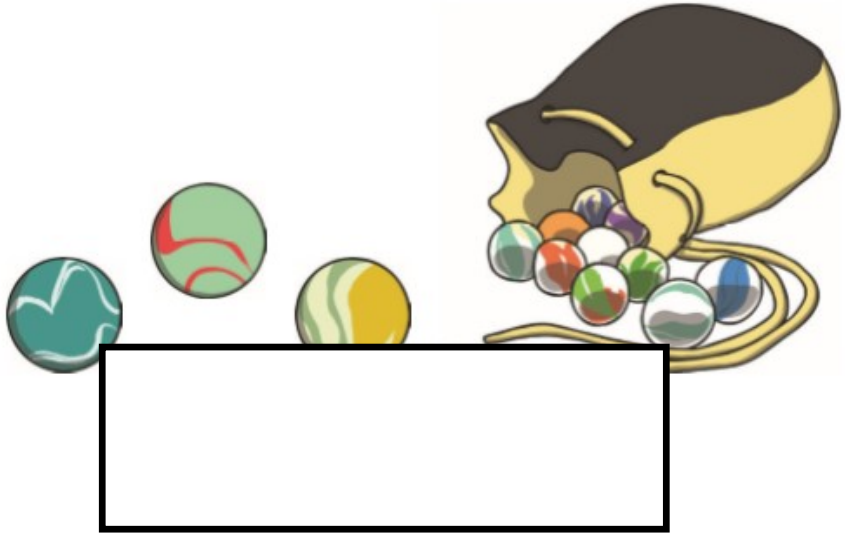

If you had 10 marbles and 2 of them have rolled away, how many of them would you have left?

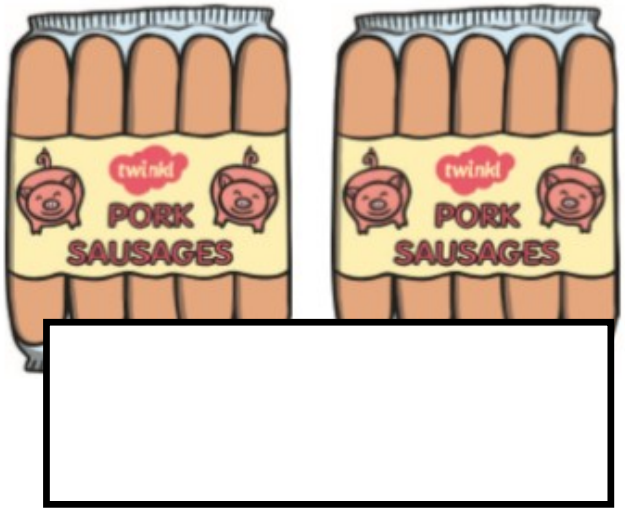

If you had 10 sausages in a pack and you have cooked 4 of them, how many sausages would you have left in the packet?

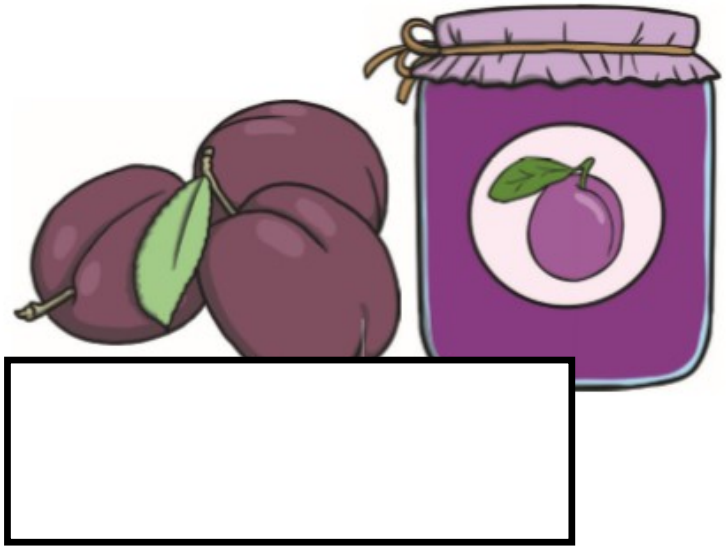

If you had 20 plums and you use 13 to make jam, how many would you have left?