Maths Word Problems.

Find the sum in the problem. Try to write the sum out using the correct mathematical signs.

Example:

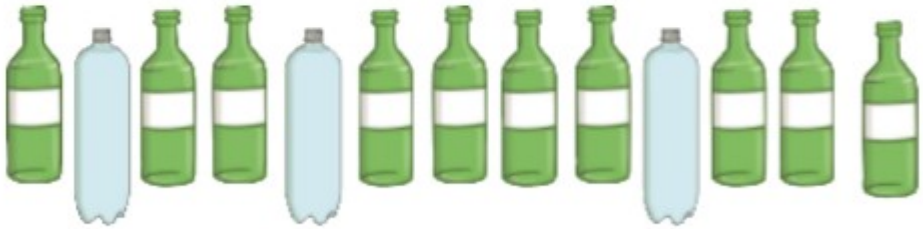

If you had 10 glass bottles and 3 plastic bottles, how many bottles are there altogether?

10 + 3 = 13

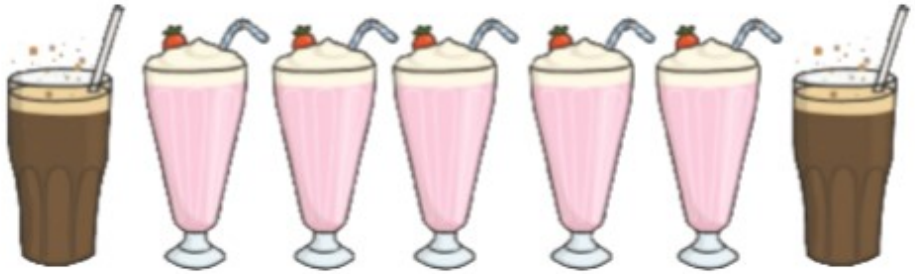

If you had 5 milkshakes and 2 fizzy drinks, how many drinks do you have in total?

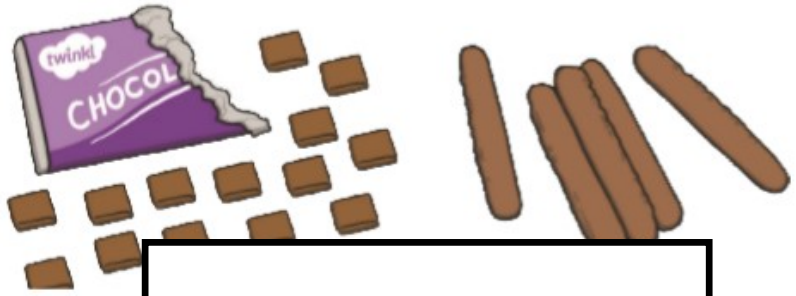

If you had 14 squares of chocolate and 5 chocolate fingers, how many do you have in total?

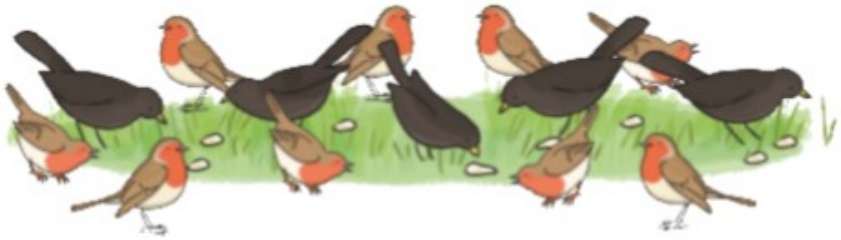

If you have 5 blackbirds and 9 robins in your garden, how many are there?

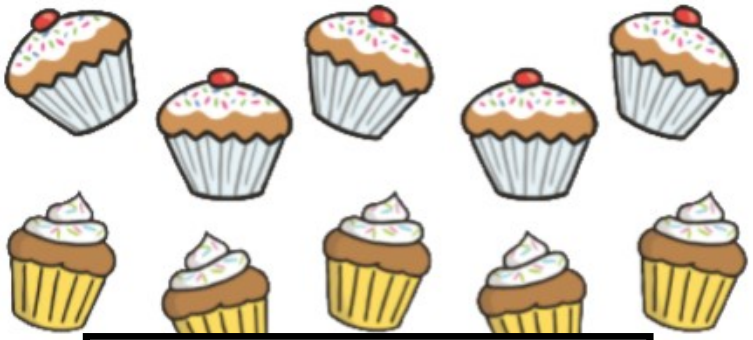

If you had 5 cherry cakes and 5 plain cakes, how many would you have altogether?

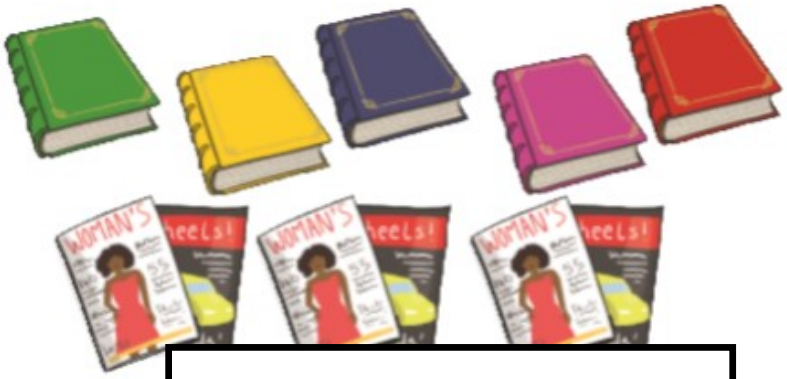

If you had 5 books and 6 magazines, how many do you have?

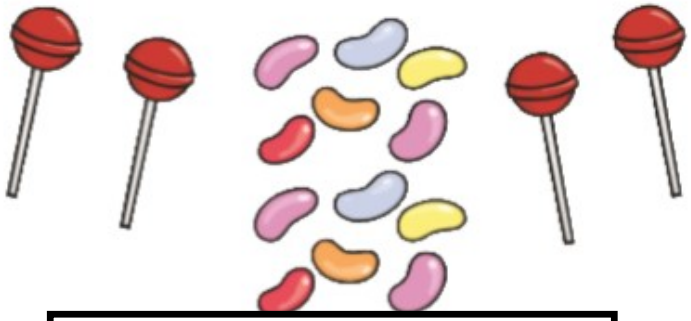

If you had 12 jelly beans and 4 lollipops, how many would you have in total?

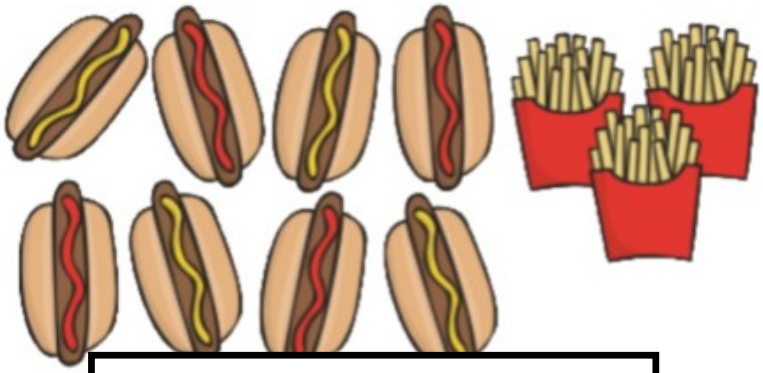

If you had 8 hotdogs and 3 portions of chips, how many would you have altogether?

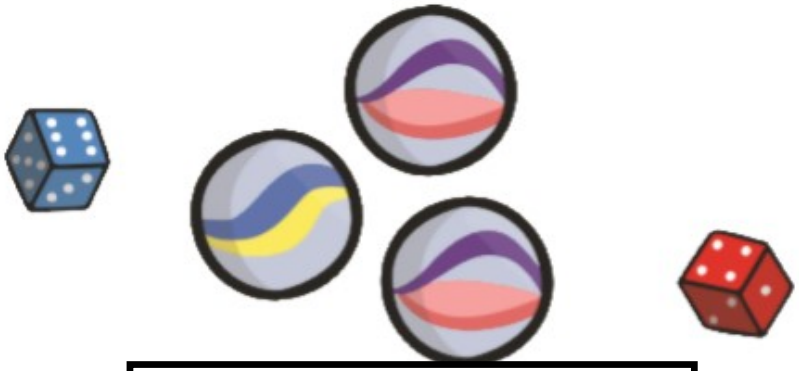

If you had 3 marbles and 2 dice, how many do you have in total?

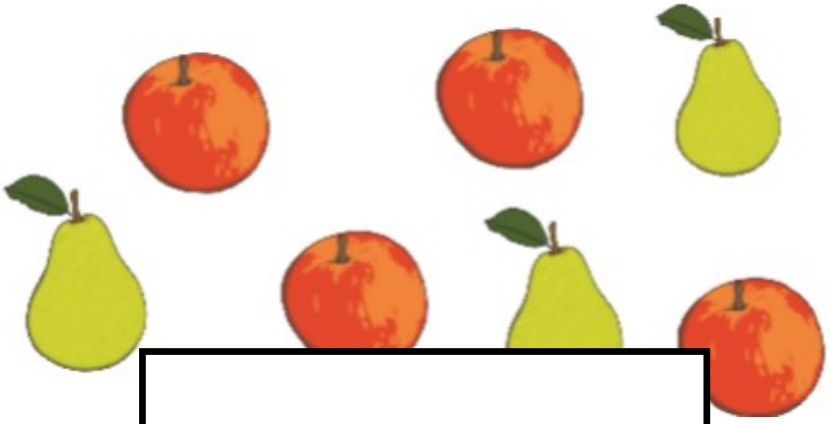

If you had 4 apples and 3 pears, how many do you have?