Maths Word Problems.

Find the sum in the problem. Try to write the sum out using the correct mathematical signs.

Example:

1.

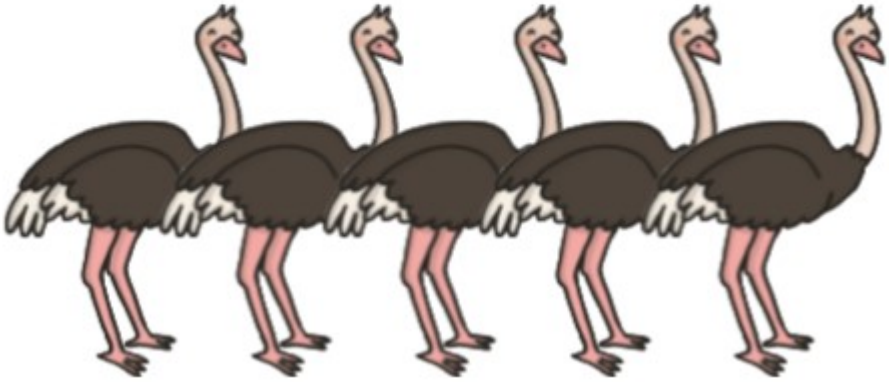

7 ostriches run through the desert.
They join a group of 9 ostriches
How many are there now?

7 + 9 = 16

2.

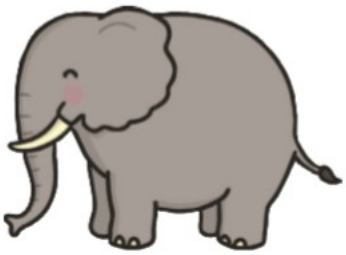

A herd of 11 elephants joins up with another herd of 5.
How many elephants are there now?

3.

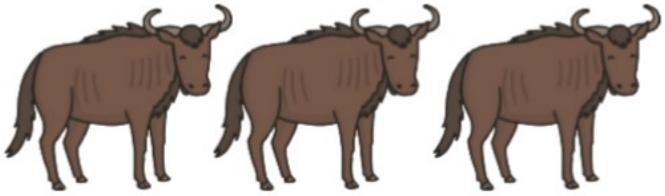

There are 17 wildebeest on the plain. 9 leave to find water.
How many are on the plain now?

4.

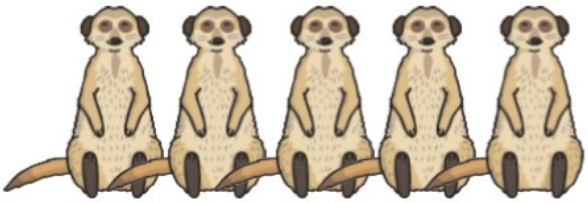

14 meerkats are foraging for food.
An eagle flies over and 7 run away.

How many are left?

5.

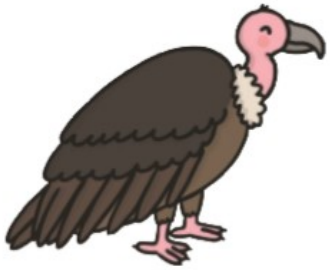

13 vultures are sitting in a tree. 5 more fly down to join them.
How many vultures are in the tree?

6.

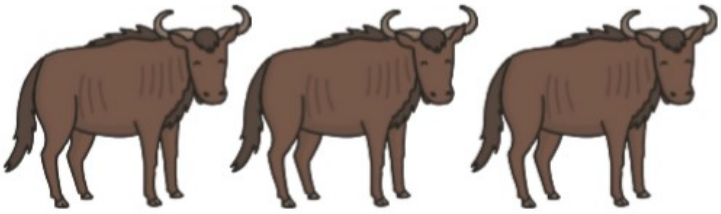

20 wildebeest are grazing. 12 get scared and run away.

How many wildebeest are left?

Make your own word problem: