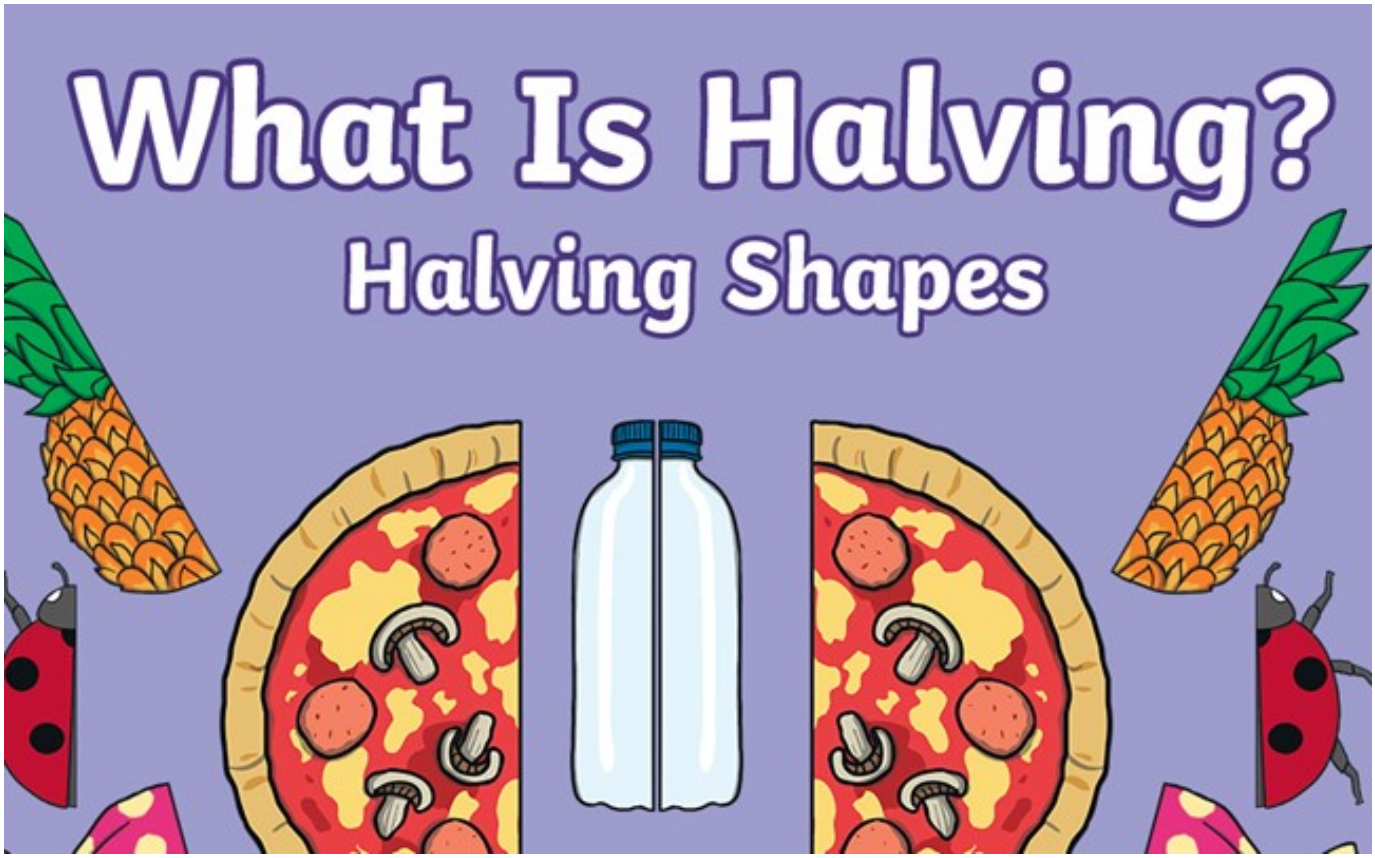

What Is Halving?

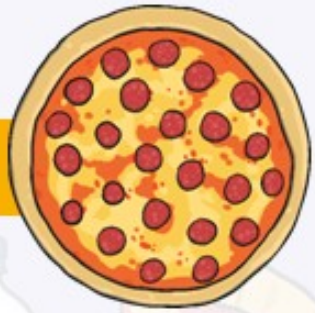

This is the **whole** pizza.

The pizza has been cut into 2 **halves**.
Each piece is the same size.

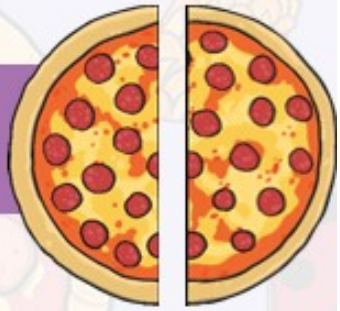

This is one **half** of the pizza.

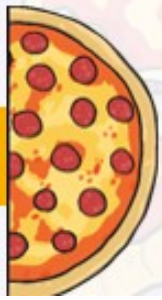

Making Halves

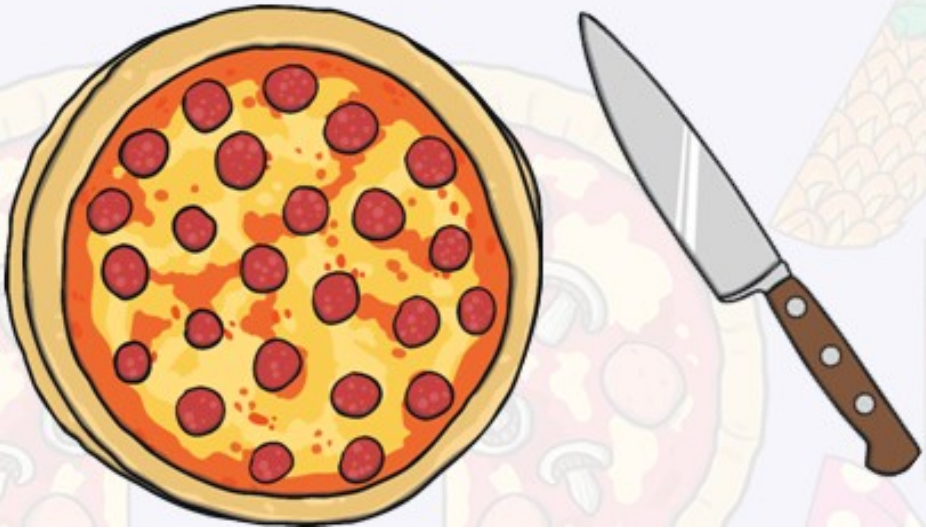

This is a **whole** pizza.
Can you cut it into two **halves**?

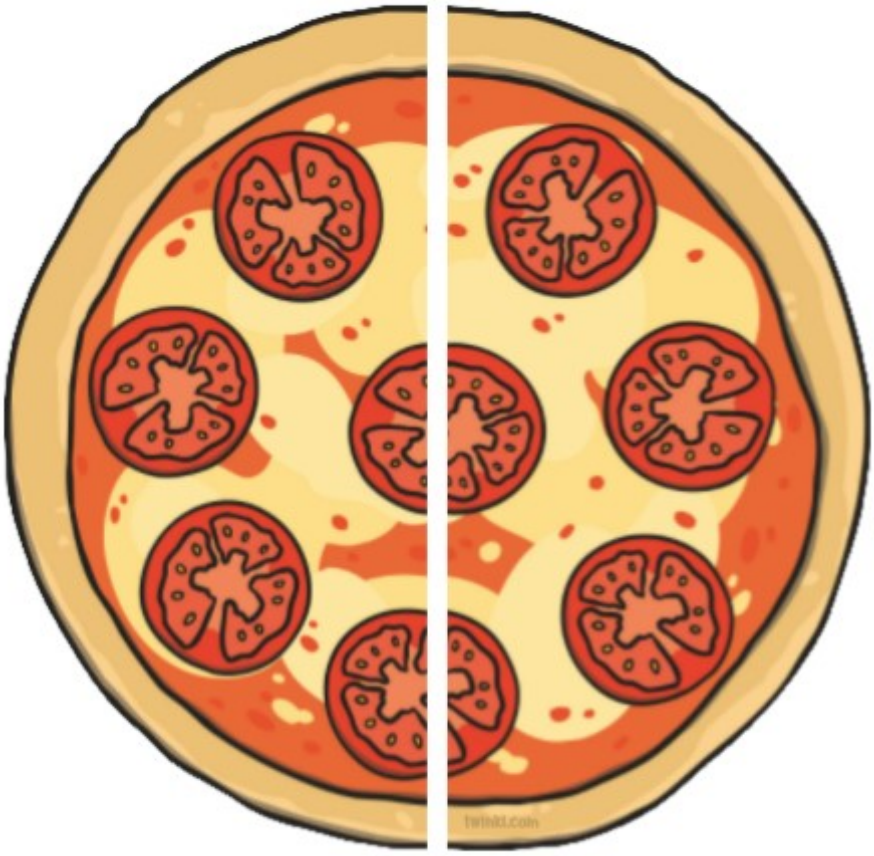

You have made two **halves**. Each piece is a **half**.

Finding Halves

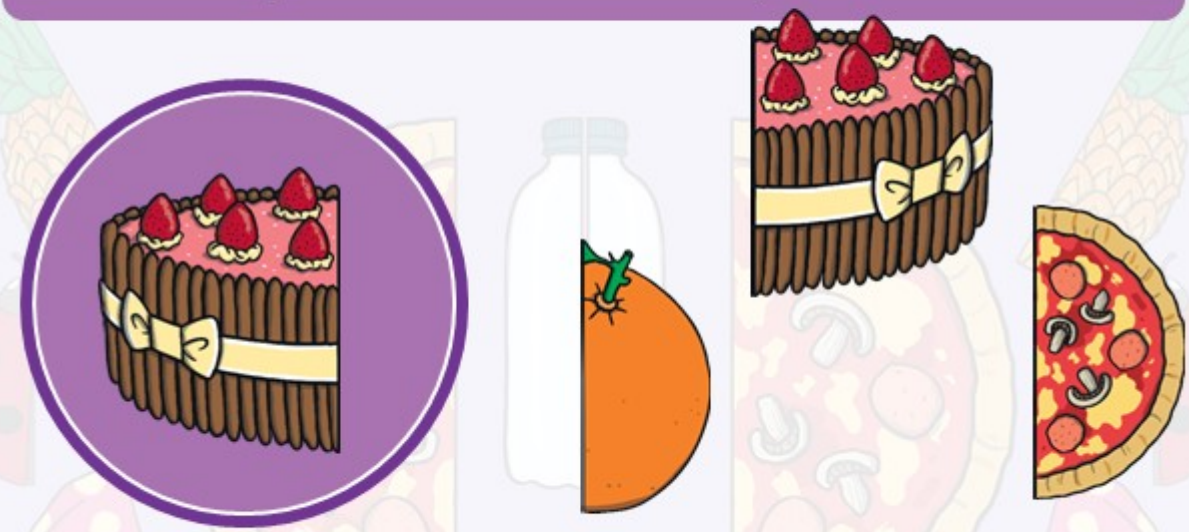

Half of this cake is missing. Can you find the other **half**? Cut out the pieces or draw the two halves of the cake.

The two **halves** make a **whole**.

Finding Halves

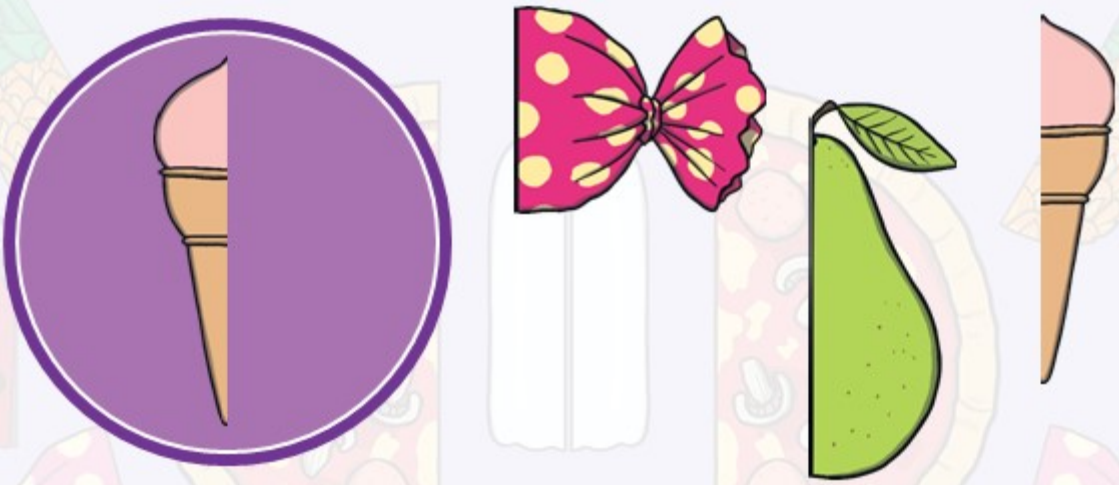

Half of this ice cream is missing. Can you find the other **half**?

Each **half** is the same size.